# Count and sum the images.

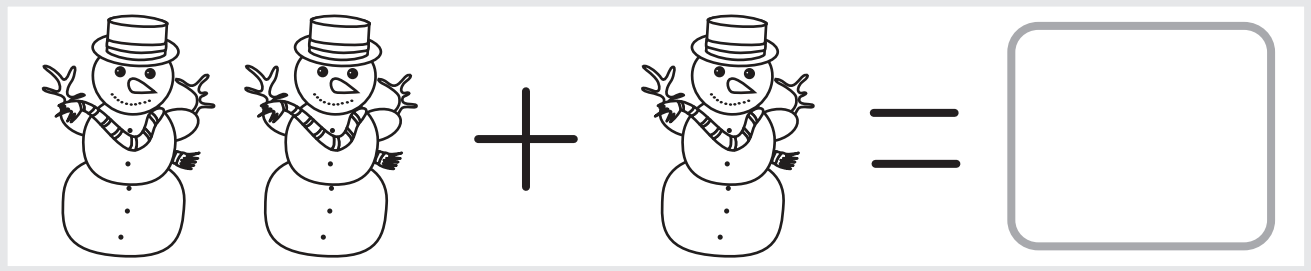

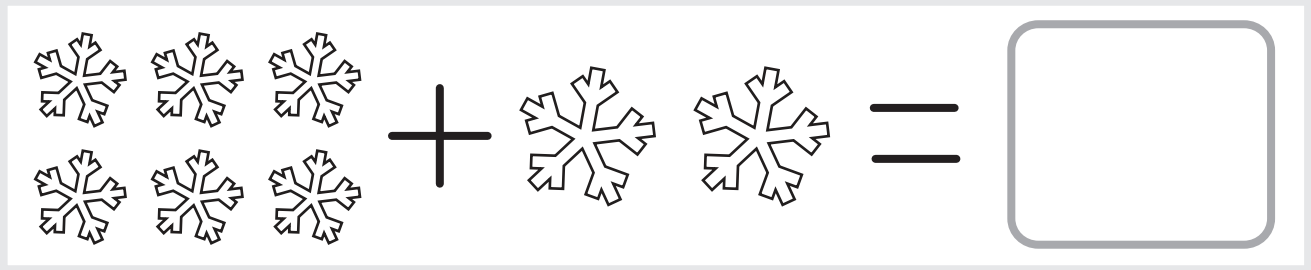

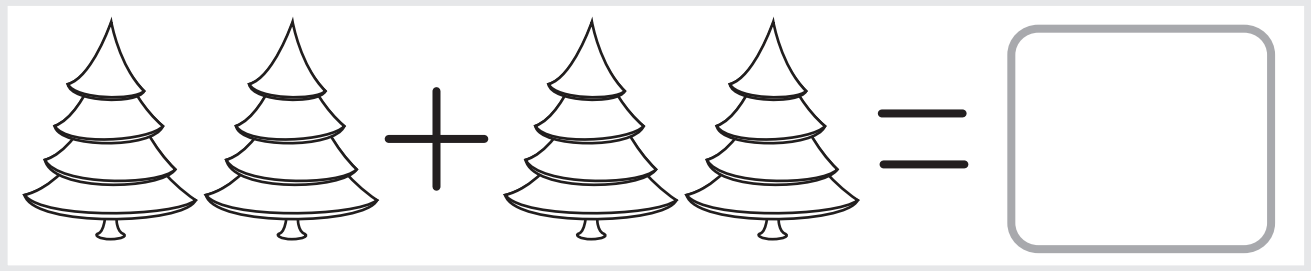

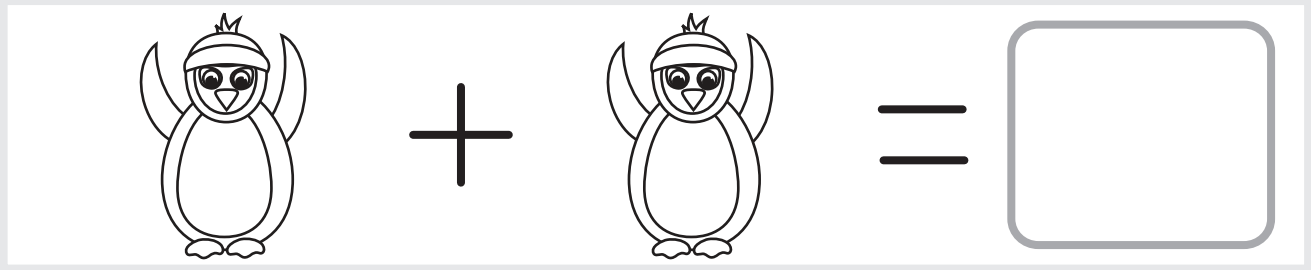

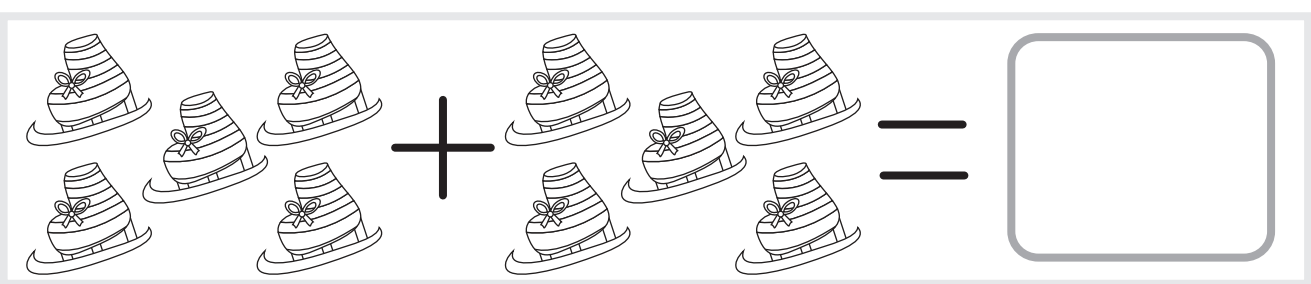

# Write the result.

itsy bitsy fun

© Copyright Itsy Bitsy Fun | www.itsybitsyfun.com | For personal and school use only!
You may not alter, copy or upload these files online.

# Count and sum the images.

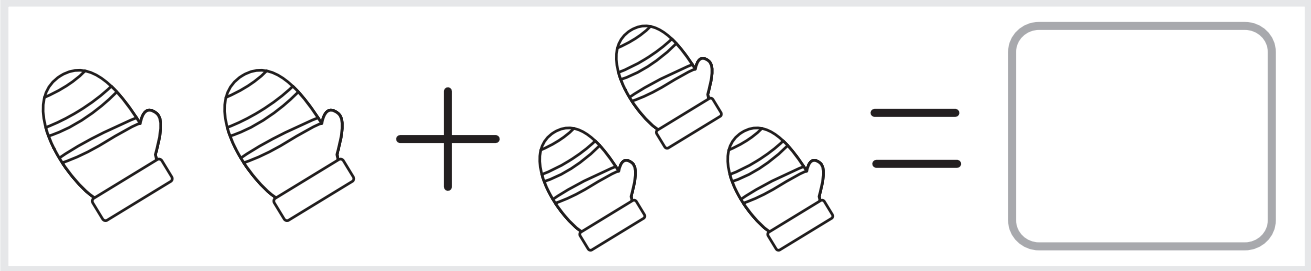

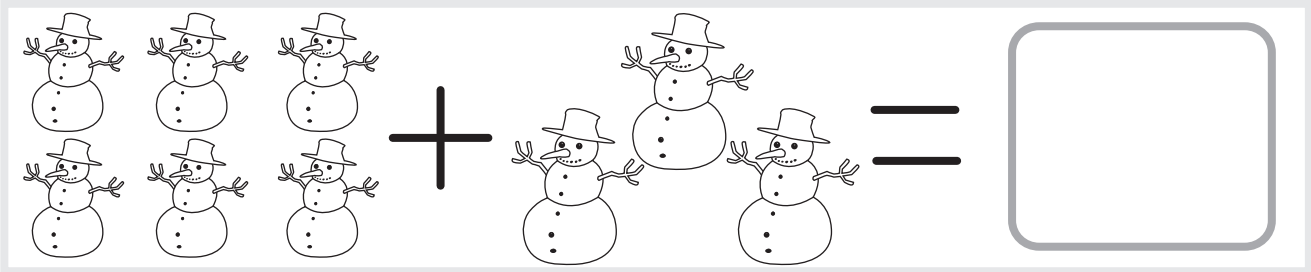

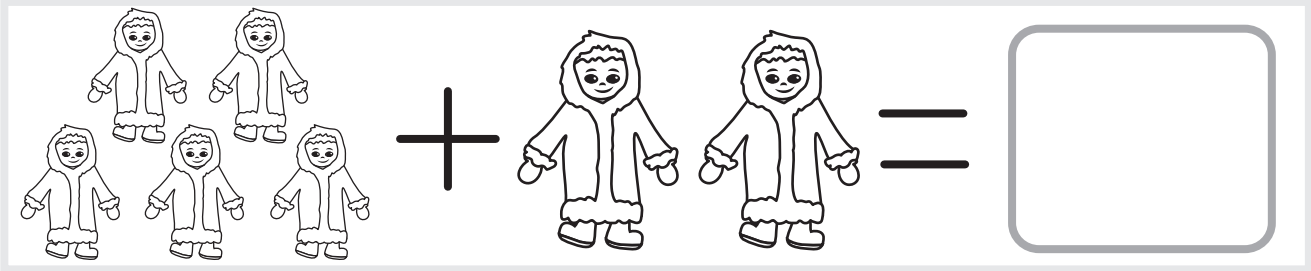

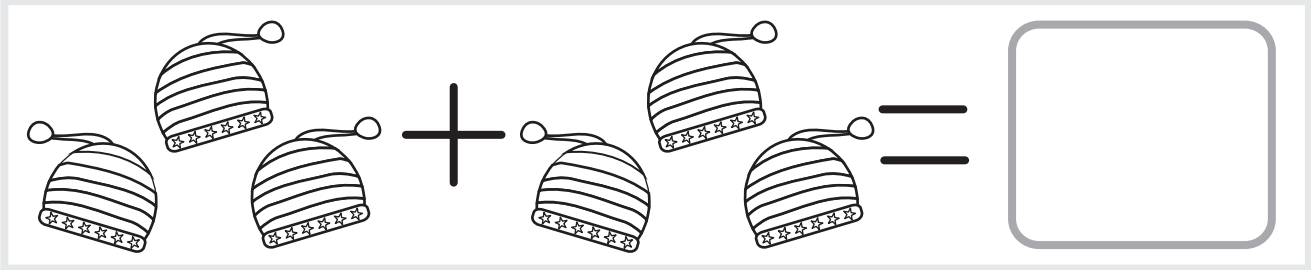

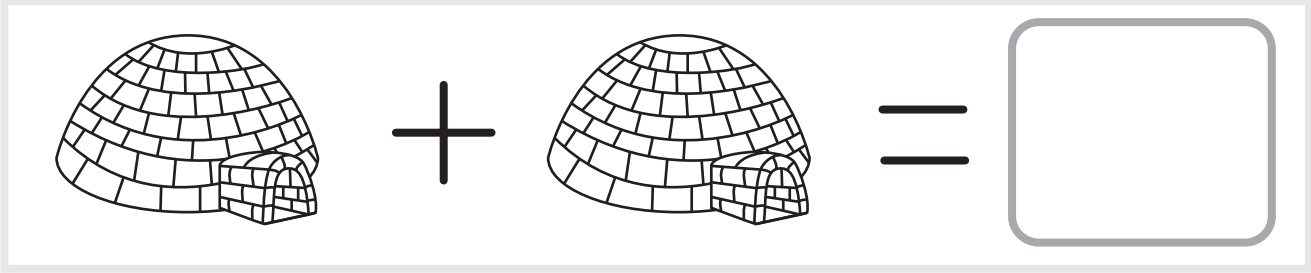

# Write the result.

itsy bitsy fun

© Copyright Itsy Bitsy Fun | www.itsybitsyfun.com | For personal and school use only!
You may not alter, copy or upload these files online.

# Color the correct sum of images.

5 + 1 =

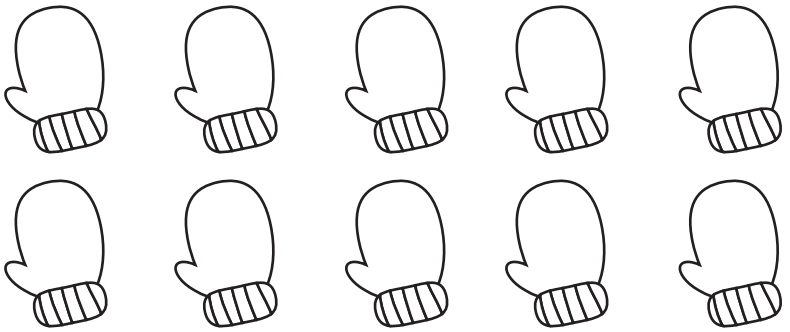

2 + 3 =

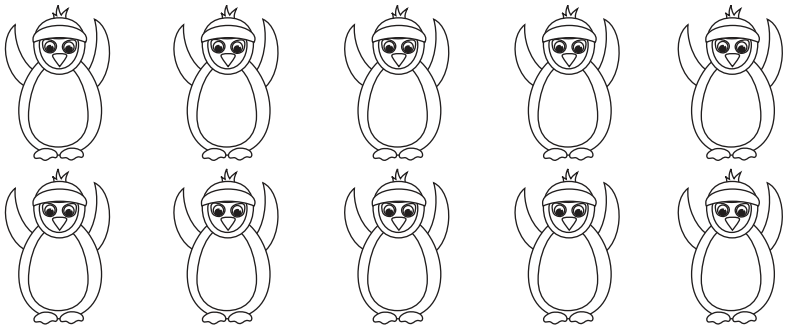

4 + 6 =

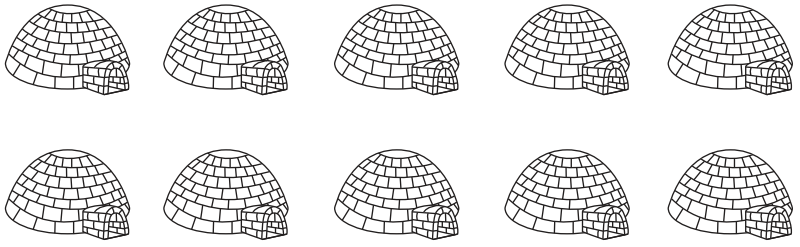

2 + 1 =

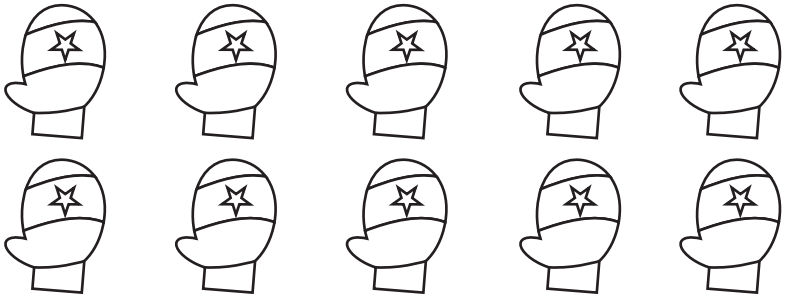

4 + 5 =

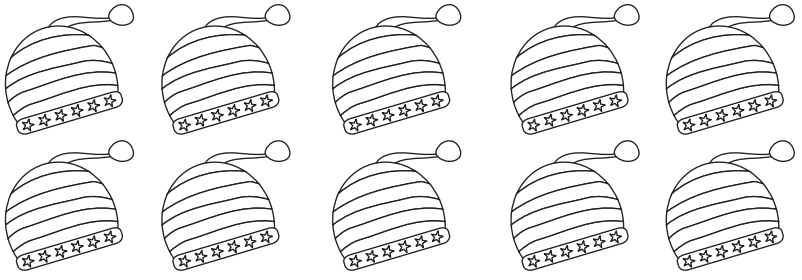

itsy bitsy fun

© Copyright Itsy Bitsy Fun | www.itsybitsyfun.com | For personal and school use only!
You may not alter, copy or upload these files online.

# Color the correct sum of images.

2 + 2 =

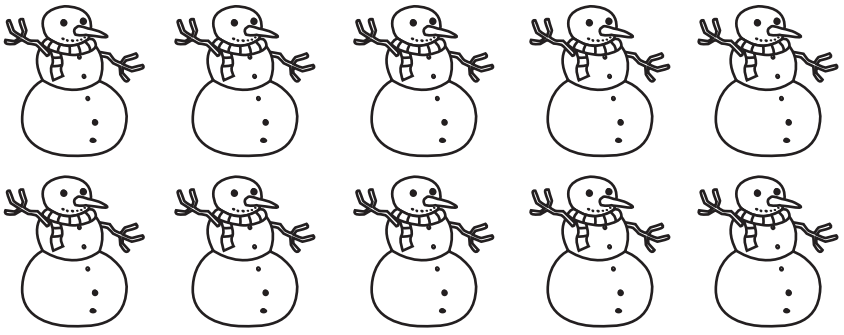

3 + 5 =

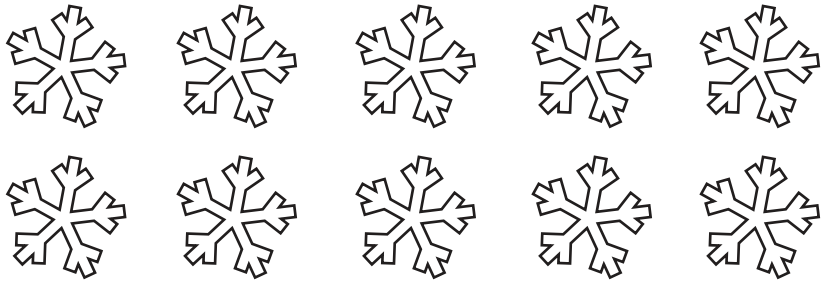

1 + 1 =

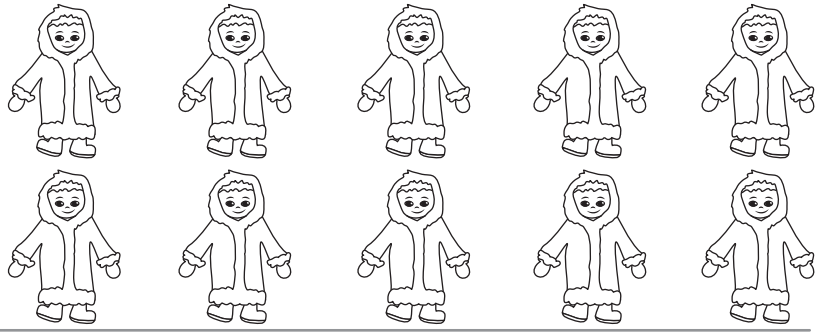

5 + 2 =

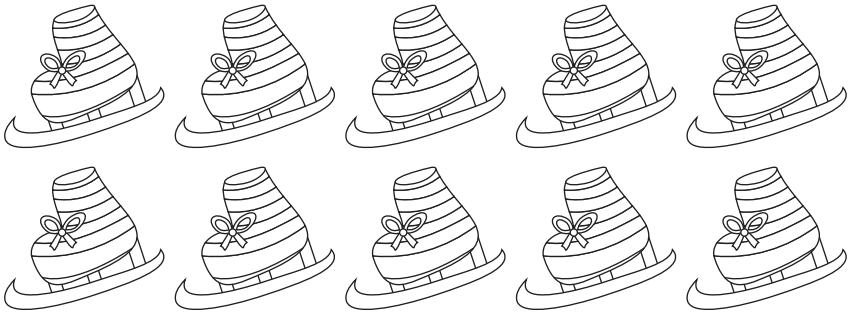

1 + 0 =

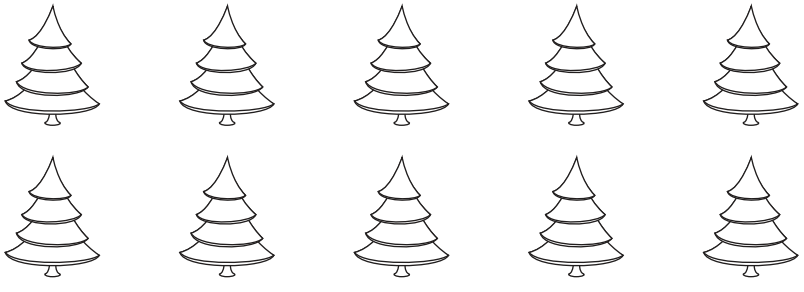

© Copyright Itsy Bitsy Fun | www.itsybitsyfun.com | For personal and school use only!
You may not alter, copy or upload these files online.

# Circle the correct answer.

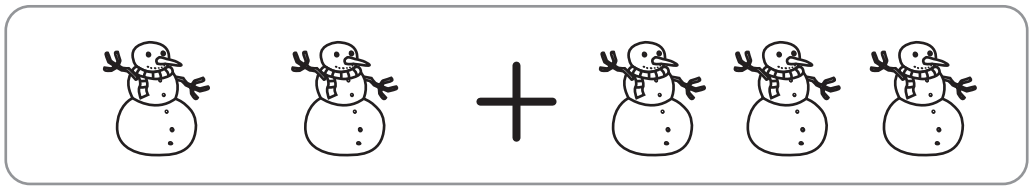

5 3 2 6

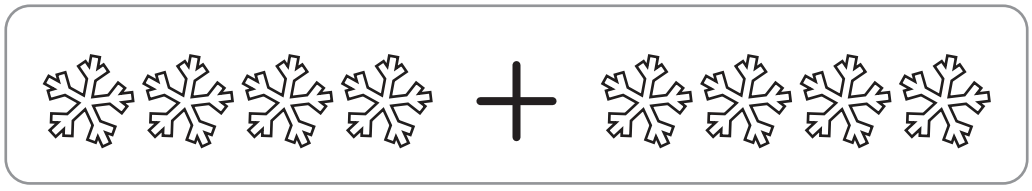

4 7 9 8

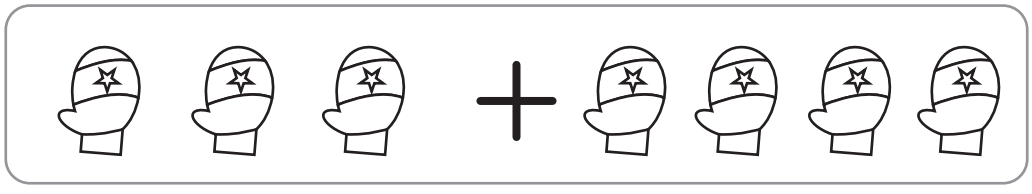

7 10 6 5

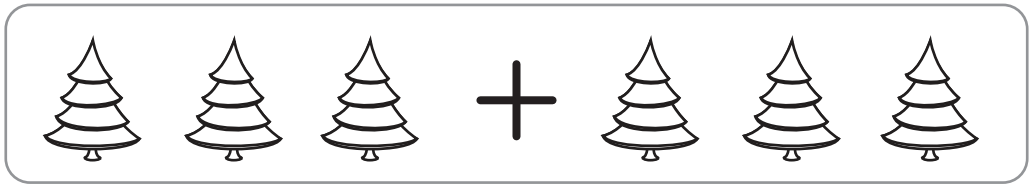

2 8 6 3

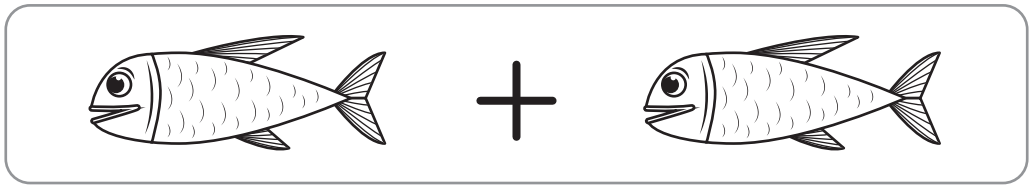

2 2 6 3

itsy bitsy fun

© Copyright Itsy Bitsy Fun | www.itsybitsyfun.com | For personal and school use only!
You may not alter, copy or upload these files online.

# Circle the correct answer.

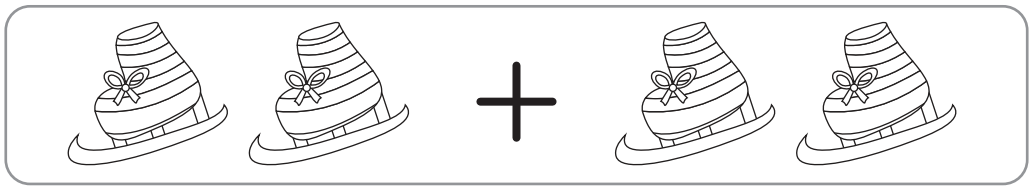

1 4 8 5

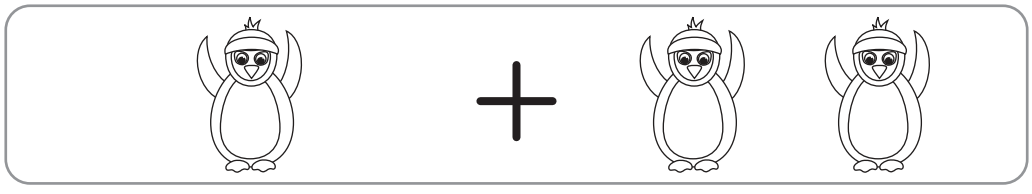

9 2 5 3

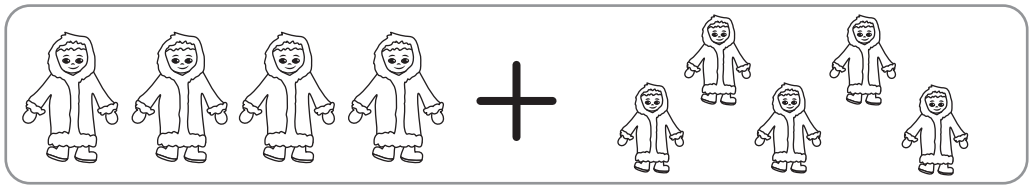

9 10 6 5

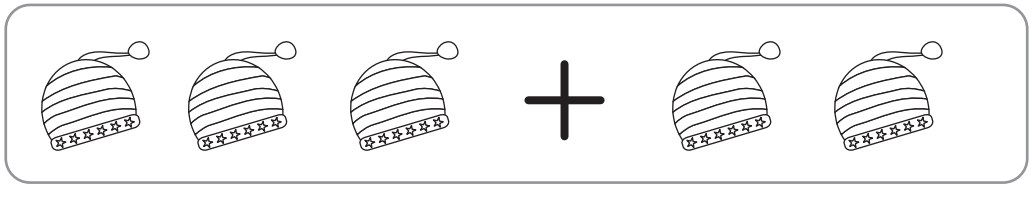

8 1 5 4

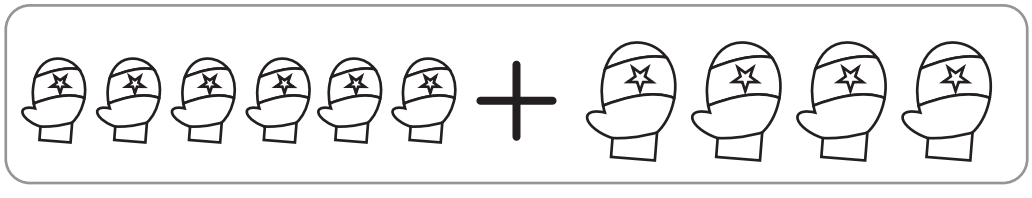

7 5 2 10

itsy bitsy fun

© Copyright Itsy Bitsy Fun | www.itsybitsyfun.com | For personal and school use only!
You may not alter, copy or upload these files online.